basic education

Department:
Basic Education
REPUBLIC OF SOUTH AFRICA

NATIONAL SENIOR CERTIFICATE

GRADE 12

ENGINEERING GRAPHICS AND DESIGN P1

FEBRUARY/MARCH 2014

MARKS: 100

TIME: 3 hours

This question paper consists of 6 pages.

INSTRUCTIONS AND INFORMATION

1. This question paper consists of FOUR questions.
2. Answer ALL the questions.
3. ALL drawings are in first-angle orthographic projection, unless otherwise stated.
4. ALL drawings must be completed using instruments, unless otherwise stated.
5. ALL answers must be drawn accurately and neatly.
6. ALL the questions must be answered on the QUESTION PAPER as instructed.
7. ALL the pages must be re-stapled in numerical sequence, irrespective of whether the question was attempted.
8. Time management is essential in order to complete all the questions.
9. Print your examination number in the block provided on every page.
10. Any details or dimensions not given must be assumed in good proportion.

FOR OFFICIAL USE ONLY

QUESTION	MARKS OBTAINED			½	SIGN	MODERATED			½	SIGN	
1											
2											
3											
4											
TOTAL											
	2	0	0			2	0	0			

FINAL CONVERTED MARK	CHECKED BY
100	

COMPLETE THE FOLLOWING:
CENTRE NUMBER
CENTRE NUMBER
EXAMINATION NUMBER
EXAMINATION NUMBER

Copyright reserved

STAPLE

SIDE LENGTHS AND CORNER HEIGHTS ON ERF NUMBER 1098 PIETERMARITZBURG. SURVEYED ON 01-04-2011	
LENGTHS IN METRES	HEIGHTS IN METRES
AB = 75	A = 73,8
BC = 34	B = 77,6
CD = 25,5	C = 77,9
DE = 13,5	D = 77,0
EF = 49,5	E = 76,9
FA = 47,5	F = 72,4

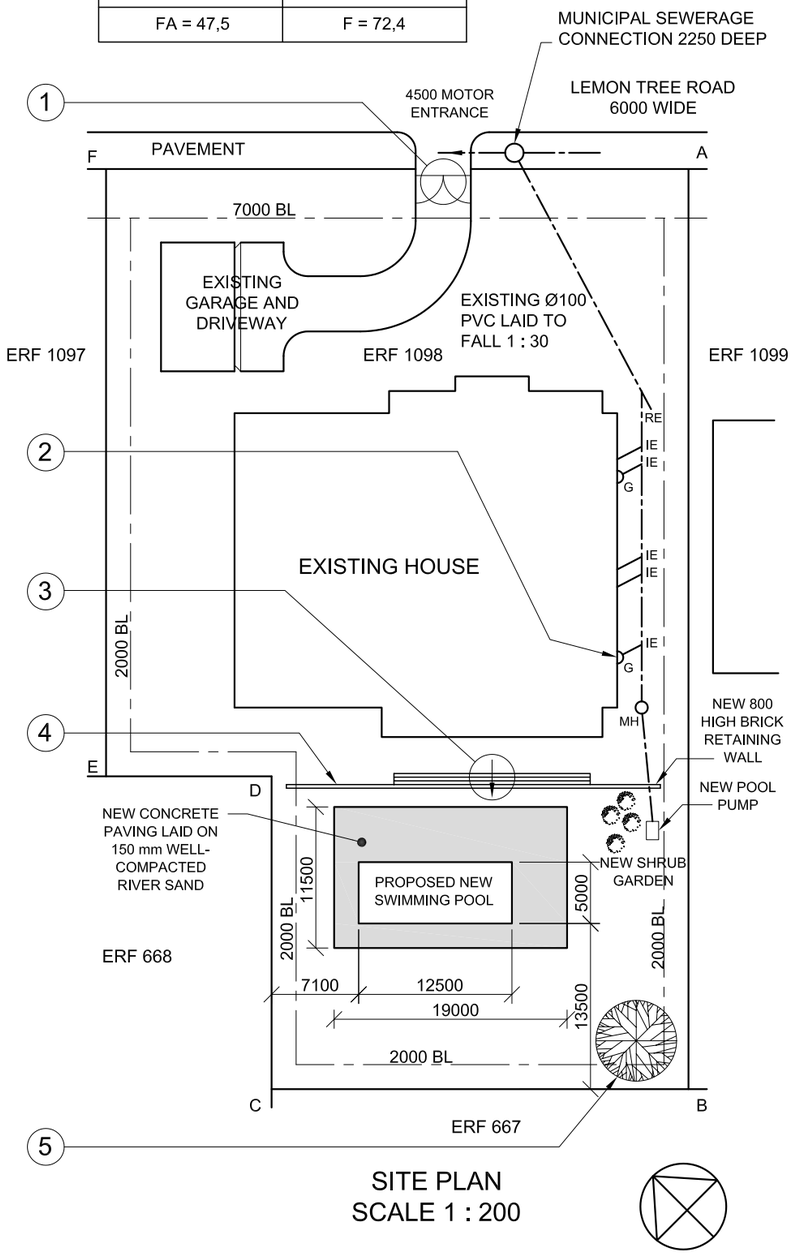

SITE PLAN
SCALE 1 : 200

NOTE:
Contractors must verify all dimensions and levels on site before commencing work. Architects to be notified immediately of any discrepancies.

20. In the space below, draw, in neat freehand, the front view and top view of the *SANS 10143* graphical symbol (convention) for a SHOWER.

ARCHITECT'S SIGNATURE .....

CLIENT'S SIGNATURE .....

REVISION	DATE	DESCRIPTION

PRINTED BY PATSY PRINTERS	DATE OF PRINT 17-02-2014

DRAWING TITLE
SITE PLAN

PROJECT NUMBER 2014-001	DRAWN BY P XABA	DATE 19-01-2014
REFERENCE CODE DBE-2014-01	CHECKED BY P THAKER	DATE 05-02-2014
DRAWING NUMBER 13-001-SIP	APPROVED BY M ZUNGU	DATE 14-02-2014

PROJECT
PROPOSED NEW SWIMMING POOL FOR AM MBUTU ON ERF NUMBER 1098 AT 87 LEMON TREE ROAD, PIETERMARITZBURG

BUDGET DRAUGHTING
26 CHURCH STREET
PIETERMARITZBURG
Tel: 033 245 3434

QUESTION 1: ANALYTICAL (CIVIL)

Given:
The site plan of an existing house with a proposed new swimming pool, a title panel and a table of questions. The drawing has not been prepared to the indicated scale.

Instructions:
Complete the table below by neatly answering the questions, which all refer to the accompanying drawing and title panel. **[30]**

	QUESTIONS	ANSWERS		
1	On what date was the plan approved?		1	
2	Who prepared the site plan?		1	
3	What scale is indicated for the drawing?		1	
4	What is the project number?		1	
5	What is the name of the draughting firm?		1	
6	How many stands border erf number 1098?		1	
7	What is the fall on the existing sewerage line?		1	
8	How deep is the municipal sewerage connection in metres?		1	
9	Name the encircled feature at 1.		1	
10	Name the feature labelled 'G' at 2.		1	
11	What does the arrow in the circle at 3 indicate?		1	
12	Name the feature at 4.		1	
13	Name the feature at 5.		1	
14	Which elevation of the existing house faces the pool?		1	
15	How long is the north-eastern boundary line of erf 1098 in metres?		2	
16	What is the width and length of the swimming pool in metres?		2	
17	Determine the area of the concrete paving around the swimming pool in square metres. Show ALL calculations.		3	
18	Determine the perimeter of erf 1098 in metres. Show ALL calculations.		3	
19	Determine the shortest distance from the swimming pool to the south-eastern building line in metres. Show ALL calculations.		3	
20	In the space provided in the title panel, draw, in neat freehand, the front view and top view of the *SANS 10143* graphical symbol (convention) for a SHOWER.		3	
		TOTAL	**30**	

EXAMINATION NUMBER	
EXAMINATION NUMBER	2

Copyright reserved

STAPLE

QUESTION 2:

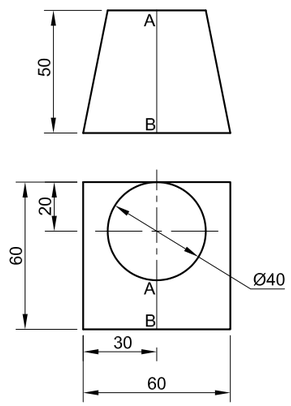

TRANSITION PIECE

Given:
The front view and top view of a square-to-round transition piece.

Instructions:
Draw, to scale 1 : 1, the following:
2.1 The given front view and top view
2.2 The development of the surface of the transition piece. Make **AB** the seam.

Show ALL necessary construction. **[35]**

AB IS THE SEAM.

ASSESSMENT CRITERIA					
1	GIVEN	5			
2	CONSTRUCTION	4			
3	TRUE LENGTHS	8			
4	DEVELOPMENT	18			
TOTAL		**35**			

EXAMINATION NUMBER

EXAMINATION NUMBER 3

Copyright reserved

STAPLE

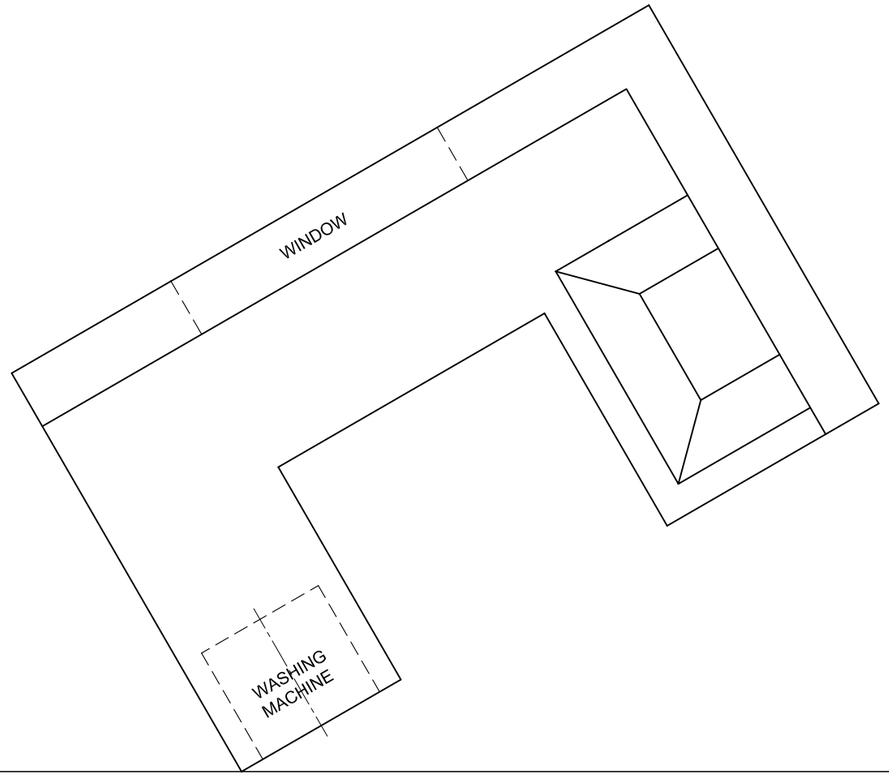

PP

QUESTION 3:

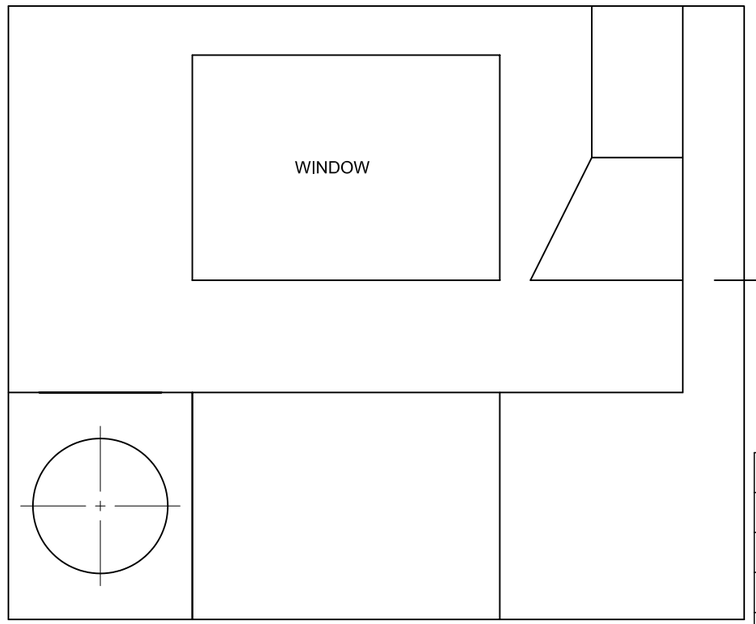

PERSPECTIVE

Given:
Two views showing the interior of a kitchen and the information needed to draw a two-point perspective drawing
PP – Picture plane
HL – Horizon line
GL – Ground line
SP – Station point

Instructions:
Complete the perspective drawing.

- Align the drawing sheet with the ground line (GL).
- Determine and label the vanishing points.
- Show ALL necessary construction.
- Show the wall thickness at the window.
- Show the depth of the washing machine drum.
- NO hidden detail is required. **[39]**

HL

HL

GL

SP

ASSESSMENT CRITERIA					
1	CONSTRUCTION + VPs	6			
2	WALLS + CUPBOARDS	17½			
3	EXTRACTOR + CIRCLES	15½			
	TOTAL	**39**			

EXAMINATION NUMBER

EXAMINATION NUMBER 4

Copyright reserved

ROOF COMPONENTS	
	115 x 38 WALL PLATE
	75 x 50 PURLINS
300 300	ROOF CAP

ELECTRICAL SYMBOLS

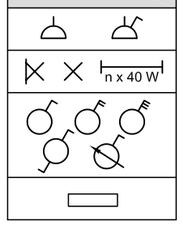

WINDOW AND DOOR SCHEDULE

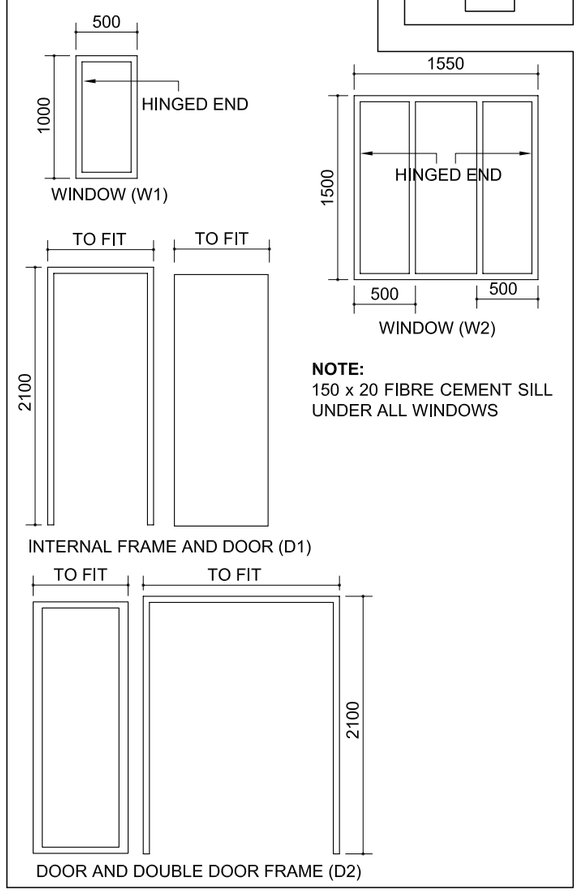

NOTE:
150 x 20 FIBRE CEMENT SILL UNDER ALL WINDOWS

FIXTURES

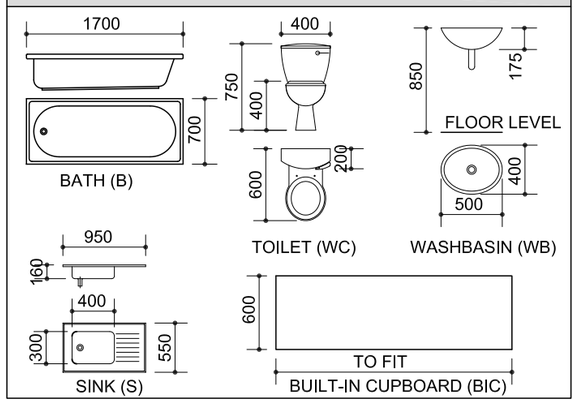

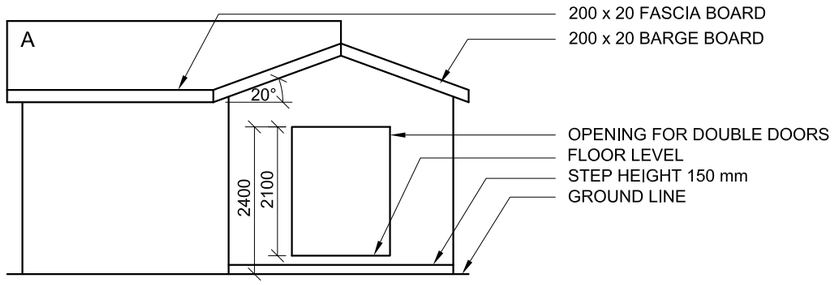

INCOMPLETE NORTH ELEVATION

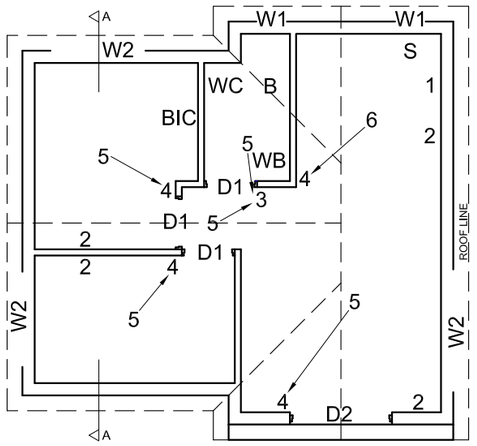

FIXTURES:

D1	INTERIOR DOOR OPENINGS
D2	DOUBLE DOOR OPENING
W1	WINDOW OPENINGS
W2	WINDOW OPENINGS
S	SINK
B	BATH
WC	TOILET
WB	WASHBASIN
BIC	BUILT-IN CUPBOARD

ELECTRICAL FITTINGS:
1. DISTRIBUTION BOARD
2. SWITCH SOCKET OUTLET
3. TWO-POLE LIGHT SWITCH
4. SINGLE-POLE LIGHT SWITCH
5. CEILING LIGHT
6. 2 x 40 W FLUORESCENT TUBES
NOTE:
THE ARROW SHOWS THE LIGHT CONNECTION TO THE SWITCH.

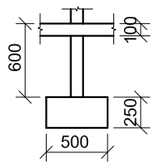

INCOMPLETE FLOOR PLAN

INCOMPLETE FOUNDATION AND INTERNAL WALL DETAIL

ROOF NOTES:
15 mm FIBRE CEMENT SHEETS ON 75 x 50 mm PURLINS @ 950 mm c/c

114 x 38 mm ROOF TRUSSES ON 114 x 38 mm WALL PLATES

ROOF PITCH 20° WITH 200 x 20 mm FASCIA BOARD AND 200 x 20 mm BARGE BOARDS ON THE GABLES

PLASTER CEILING BOARD ON 38 x 38 mm BRANDERING @ 750 mm c/c

FLOOR FINISH:

BEDROOMS:	CARPET
BATHROOM:	TILES
KITCHEN:	TILES
LIVING ROOM:	TILES

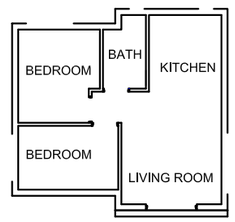

ROOM DESIGNATIONS

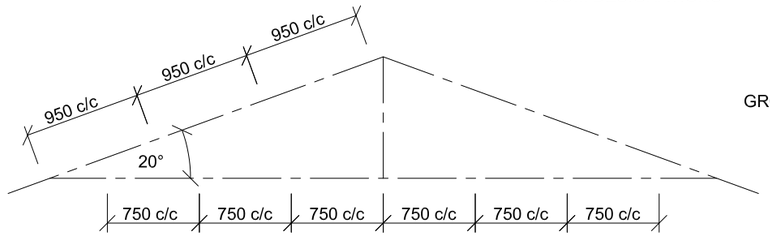

SCHEMATIC DIAGRAM OF A ROOF TRUSS FOR ROOF A

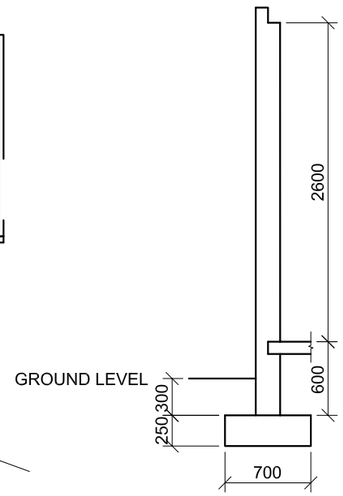

INCOMPLETE FOUNDATION AND EXTERNAL WALL DETAIL

QUESTION 4: CIVIL DRAWING

Given:
- The incomplete north elevation of a new **house**, showing the walls, the entrance opening, the roof and notes
- The incomplete floor plan, showing the walls, position of the doors, windows, fixtures and the electrical fittings
- Roof notes and a schematic diagram of a roof truss
- The floor finishes and a diagram showing the room designations
- The incomplete foundation, wall detail of an internal and an external wall
- A table of roof components
- A table of electrical symbols
- A window and door schedule
- A table of fixtures
- The incomplete floor plan of the new **house**, drawn to scale 1 : 50, on page 6

Instructions:
- Answer this question on page 6.
- Using the given incomplete floor plan, draw, in first-angle orthographic projection and to scale 1 : 50, the following views of the new **house**:
  4.1 The complete floor plan
  4.2 The north elevation
  4.3 A sectional elevation on cutting plane A-A
- ALL drawings must comply with the **guidelines** and **graphical symbols** contained in the *SANS 10143.*

SPECIFICATIONS:

THE FLOOR PLAN
Add the following features to the drawing:
- ALL the doors and windows
- ALL the fixtures as indicated by the abbreviations
- ALL the electrical fittings as indicated by the numbers
- ALL hatching detail

THE NORTH ELEVATION
Show the following features on the drawing:
- The outside walls and the finished floor level
- The double doors and step
- The roof detail, including the barge boards and fascia board

THE SECTIONAL ELEVATION
Show the following features on the drawing:
- The complete foundation, wall, slab, roof and ceiling detail
- The window detail, with a double lintel
- The detail of the window on the east-facing wall
- ALL hatching detail

Label the following:
- The room designations with floor finishes
- The north elevation and the sectional elevation
- Using the correct abbreviations, label the following features in the correct view: natural ground level, finished floor level and damp-proof course

NOTE:
ALL substructure hatching may be drawn in freehand. **[96]**

Copyright reserved

STAPLE

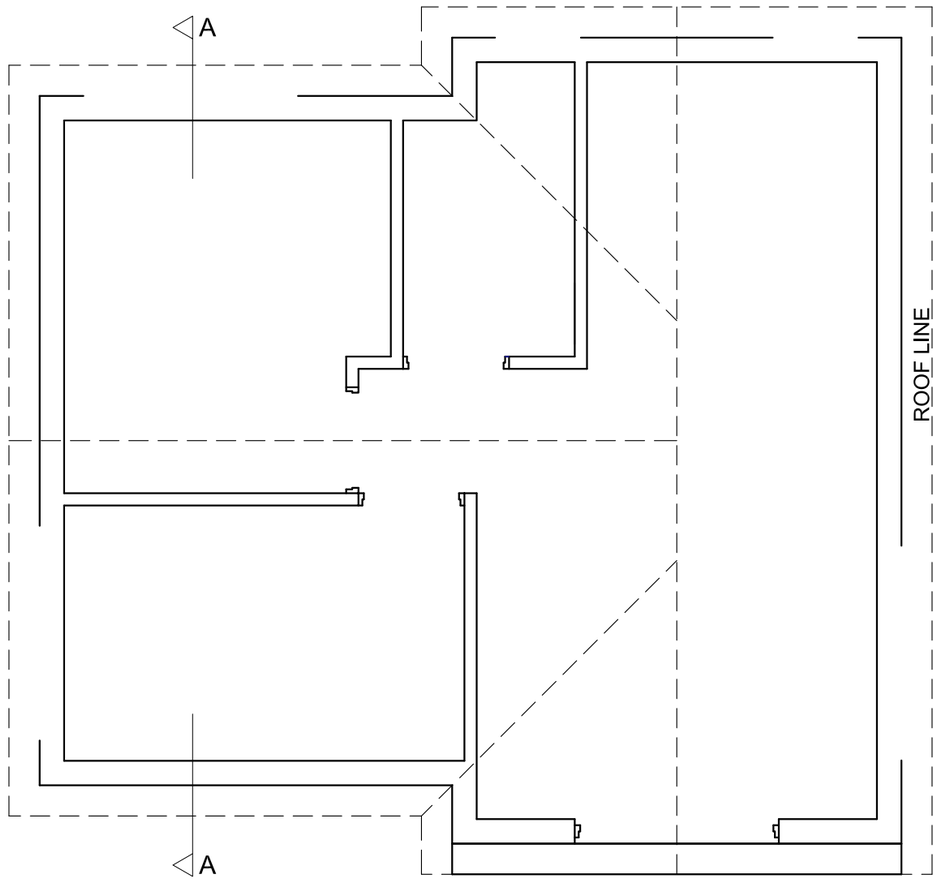

FLOOR PLAN
SCALE 1 : 50

ASSESSMENT CRITERIA					
FLOOR PLAN					
		POSSIBLE	OBTAINED	SIGN	MODERATE
1	LABELS	5			
2	ELECTRICAL	11			
3	FIXTURES	11			
4	DOORS + WINDOWS	15			
5	HATCHING	3			
SUBTOTAL		45			
NORTH ELEVATION					
1	WALLS + FFL + STEP	3			
2	ROOF + FACIA GUTTER + RWDP	6½			
3	DOOR	2			
4	LABELS	1½			
SUBTOTAL		13			
SECTIONAL ELEVATION					
1	ROOF	12			
2	WALLS + FLOOR + FOUNDATION	11½			
3	WINDOWS	7			
4	HATCHING	5			
5	LABELS	2½			
SUBTOTAL		38			
TOTAL		96			
EXAMINATION NUMBER					
EXAMINATION NUMBER					6

Copyright reserved

BASIC-EDUCATION